Name : _____ Score : _____

Teacher : _____ Date : _____

Surface Area of Prisms and Pyramids

Find the surface area of each figure. Round answers to the nearest hundredth, if necessary.

1)

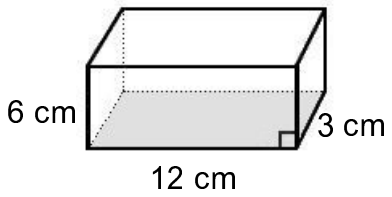

Surface Area: _____

2)

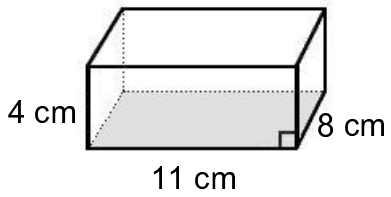

Surface Area: _____

3)

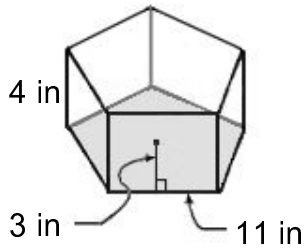

Surface Area: _____

4)

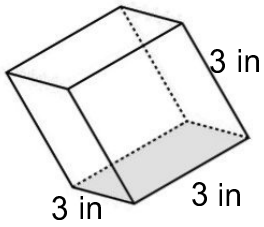

Surface Area: _____

5)

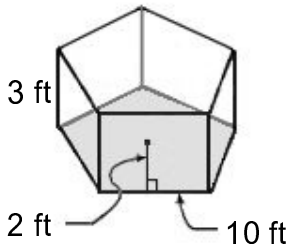

Surface Area: _____

6)

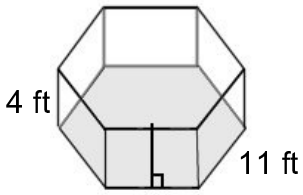

Surface Area: _____

7)

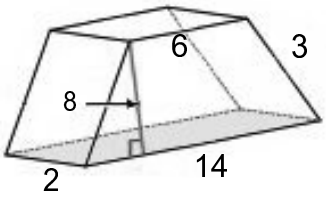

Surface Area: _____

8)

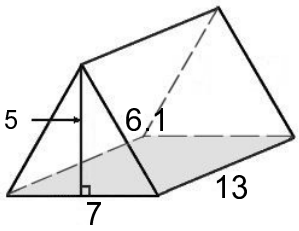

Surface Area: _____

9)

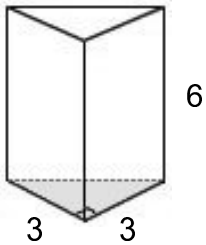

Surface Area: _____